Secondary School Examination-2020

Marking Scheme - Mathematics 30/1/1, 30/1/2, 30/1/3

General instructions

1. You are aware that evaluation is the most important process in the actual and correct assessment of the candidates. A small mistake in evaluation may lead to serious problems which may affect the future of the candidates, education system and teaching profession. To avoid mistakes, it is requested that before starting evaluation, you must read and understand the spot evaluation guidelines carefully. **Evaluation is a 10-12 days mission for all of us. Hence, it is necessary that you put in your best effortsin this process.**
2. Evaluation is to be done as per instructions provided in the Marking Scheme. It should not be done according to one's own interpretation or any other consideration. Marking Scheme should be strictly adhered to and religiously followed. **However, while evaluating, answers which are based on latest information or knowledge and/or are innovative, they may be assessed for their correctness otherwise and marks be awarded to them. In class-X, while evaluating two competency based questions, please try to understand given answer and even if reply is not from marking scheme but correct competency is enumerated by the candidate, marks should be awarded.**
3. The Head-Examiner must go through the first five answer books evaluated by each evaluator on the first day, to ensure that evaluation has been carried out as per the instructions given in the Marking Scheme. The remaining answer books meant for evaluation shall be given only after ensuring that there is no significant variation in the marking of individual evaluators.
4. Evaluators will mark(√) wherever answer is correct. For wrong answer 'X"be marked. Evaluators will not put right kind of mark while evaluating which gives an impression that answer is correct and no marks are awarded. **This is most common mistake which evaluators are committing.**
5. If a question has parts, please award marks on the right-hand side for each part. Marks awarded for different parts of the question should then be totaled up and written in the left-hand margin and encircled. This may be followed strictly.
6. If a question does not have any parts, marks must be awarded in the left-hand margin and encircled. This may also be followed strictly.
7. If a student has attempted an extra question, answer of the question deserving more marks should be retained and the other answer scored out.
8. No marks to be deducted for the cumulative effect of an error. It should be penalized only once.
9. A full scale of marks _____(example 0-100 marks as given in Question Paper) has to be used. Please do not hesitate to award full marks if the answer deserves it.
10. Every examiner has to necessarily do evaluation work for full working hours i.e. 8 hours every day and evaluate 20 answer books per day in main subjects and 25 answer books per day in other subjects (Details are given in Spot Guidelines).
11. Ensure that you do not make the following common types of errors committed by the Examiner in the past:-
    - Leaving answer or part thereof unassessed in an answer book.
    - Giving more marks for an answer than assigned to it.
    - Wrong totaling of marks awarded on a reply.
    - Wrong transfer of marks from the inside pages of the answer book to the title page.
    - Wrong question wise totaling on the title page.
    - Wrong totaling of marks of the two columns on the title page.
    - Wrong grand total.
    - Marks in words and figures not tallying.
    - Wrong transfer of marks from the answer book to online award list.
    - Answers marked as correct, but marks not awarded. (Ensure that the right tick mark is correctly and clearly indicated. It should merely be a line. Same is with the X for incorrect answer.)
    - Half or a part of answer marked correct and the rest as wrong, but no marks awarded.
12. While evaluating the answer books if the answer is found to be totally incorrect, it should be marked as cross (X) and awarded zero (0)Marks.
13. Any unassessed portion, non-carrying over of marks to the title page, or totaling error detected by the candidate shall damage the prestige of all the personnel engaged in the evaluation work as also of the Board. Hence, in order to uphold the prestige of all concerned, it is again reiterated that the instructions be followed meticulously and judiciously.
14. The Examiners should acquaint themselves with the guidelines given in the Guidelines for spot Evaluation before starting the actual evaluation.
15. Every Examiner shall also ensure that all the answers are evaluated, marks carried over to the title page, correctly totaled and written in figures and words.
16. The Board permits candidates to obtain photocopy of the Answer Book on request in an RTI application and also separately as a part of the re-evaluation process on payment of the processing charges.

Download from www.MsEducationTv.com

QUESTION PAPER CODE 30/1/1

EXPECTED ANSWER/VALUE POINTS

SECTION – A

Q. No. 1 to 10 are multiple choice type question of 1 mark each.
Select the correct option.

Q.No.		Marks
1.	If one of the zeroes of the quadratic polynomial $x^2 + 3x + k$ is 2, then the value of k is **(a)** 10 **(b)** –10 **(c)** –7 **(d)** –2 **Ans:** (b) –10	1
2.	The total number of factors of a prime number is **(a)** 1 **(b)** 0 **(c)** 2 **(d)** 3 **Ans:** (c) 2	1
3.	The quadratic polynomial, the sum of whose zeroes is –5 and their product is 6, is **(a)** $x^2 + 5x + 6$ **(b)** $x^2 - 5x + 6$ **(c)** $x^2 - 5x - 6$ **(d)** $-x^2 + 5x + 6$ **Ans:** (a) $x^2 + 5x + 6$	1
4.	The value of k for which the system of equations $x + y - 4 = 0$ and $2x + ky = 3$ has no solution, is **(a)** –2 **(b)** $\neq 2$ **(c)** 3 **(d)** 2 **Ans:** (d) 2	1
5.	The HCF and the LCM of 12, 21, 15 respectively are **(a)** 3,140 **(b)** 12,420 **(c)** 3,420 **(d)** 420,3 **Ans:** (c) 3,420	1
6.	The value of x for which 2x,(x + 10) and (3x + 2) are the three consecutive terms of an AP, is **(a)** 6 **(b)** –6 **(c)** 18 **(d)** –18 **Ans:** (a) 6	1
7.	The first term of an AP is p and the common difference is q, then its 10th term is **(a)** q + 9p **(b)** p – 9q **(c)** p + 9q **(d)** 2p + 9q **Ans:** (c) p + 9q	1
8.	The distance between the points (a cos θ + b sin θ, 0) and (0, a sin θ – b cos θ), is **(a)** $a^2 + b^2$ **(b)** $a^2 - b^2$ **(c)** $\sqrt{a^2+b^2}$ **(d)** $\sqrt{a^2-b^2}$ **Ans:** (c) $\sqrt{a^2+b^2}$	1
9.	If the point P(k, 0) divides the line segment joining the points A(2, –2) and B(–7, 4) in the ratio 1 : 2, then the value of k is, **(a)** 1 **(b)** 2 **(c)** –2 **(d)** –1 **Ans:** (d) –1	1
10.	The value of p, for which the points A(3, 1), B(5, p) and C(7, –5) are collinear, is **(a)** –2 **(b)** 2 **(c)** –1 **(d)** 1 **Ans:** (a) –2	1

Download from www.MsEducationTv.com

In Q. Nos. 11 to 15, fill in the blanks. Each question is of 1 mark.

11.

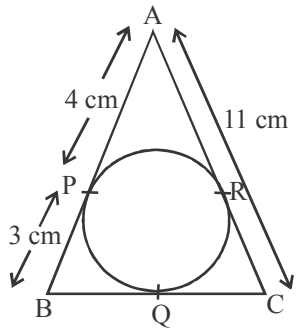

Fig. 1

In Fig. 1, ΔABC is circumscribing a circle, the length of BC is _____cm.

Ans: 10 **1**

12. Given $\Delta ABC \sim \Delta PQR$, if $\frac{AB}{PQ} = \frac{1}{3}$, then $\frac{ar(\Delta ABC)}{ar(\Delta PQR)} =$ _____.

Ans: $\frac{1}{9}$ **1**

13. ABC is an equilateral triangle of side 2a, then length of one of its altitude is _____.

Ans: $\sqrt{3}$ a **1**

14. $\frac{\cos 80°}{\sin 10°} + \cos 59° \operatorname{cosec} 31° =$ _____.

Ans: 2 **1**

15. The value of $\left(\sin^2\theta + \frac{1}{1+\tan^2\theta}\right) =$ _____.

Ans: 1 **1**

OR

The value of $(1 + \tan^2\theta)(1 - \sin\theta)(1 + \sin\theta) =$_____.

Ans: 1 **1**

Q. Nos. 16 to 20 are short answer type questions of 1 mark each.

16. The ratio of the length of a vertical rod and the length of its shadow is $1:\sqrt{3}$. Find the angle of elevation of the sun at that moment?

Ans: $\tan\theta = \frac{1}{\sqrt{3}} \Rightarrow \theta = 30°$ **1/2+1/2**

17. Two cones have their heights in the ratio 1:3 and radii in the ratio 3:1. What is the ratio of their volumes?

Ans: $\frac{r_1}{r_2} = \frac{3}{1}, \frac{h_1}{h_2} = \frac{1}{3}$ **1/2**

Download from www.MsEducationTv.com

$\therefore$ Ratio of volumes = $\dfrac{\frac{1}{3}\pi r_1^2 h_1}{\frac{1}{3}\pi r_2^2 h_2} = 3:1$ **1/2**

18. A letter of English alphabet is chosen at random. What is the probability that the chosen letter is a consonant.

Ans: P (consonant) = $\dfrac{21}{26}$ **1**

19. A die is thrown once. What is the probability of getting a number less than 3?

Ans: P (number less than 3) = $\dfrac{2}{6}$ or $\dfrac{1}{3}$ **1**

OR

If the probability of winning a game is 0.07, what is the probability of losing it?

Ans: P (losing) = 1 – 0.07 **1/2**

= 0.93 **1/2**

20. If the mean of first n natural number is 15, then find n.

Ans: $\dfrac{\frac{n(n+1)}{2}}{n} = 15$ **1/2**

$\therefore$ n = 29 **1/2**

SECTION – B

Q. Nos. 21 to 26 carry 2 marks each.

21. Show that $(a-b)^2$, (a^2+b^2) and $(a+b)^2$ are in AP.

Ans: $\left(a^2+b^2\right)-\left(a-b\right)^2 = 2ab$ **1**

$\left(a+b\right)^2-(a^2+b^2) = 2ab$ **1**

Common difference is same. $\therefore$ given terms are in AP

22.

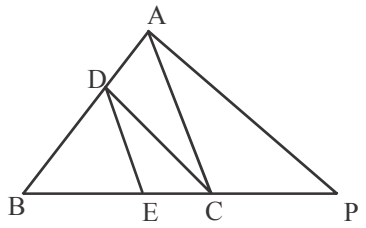

Fig 2

In Fig. 2 DE || AC and DC || AP. Prove that $\dfrac{BE}{EC} = \dfrac{BC}{CP}$.

Ans: In ΔABC, DE || AC, $\therefore \dfrac{BD}{DA} = \dfrac{BE}{EC}$ ... (i) **1**

In ΔABP, DC || AP, $\therefore \dfrac{BD}{DA} = \dfrac{BC}{CP}$ ... (ii) **1/2**

From (i) & (ii), $\dfrac{BE}{EC} = \dfrac{BC}{CP}$ **1/2**

Download from www.MsEducationTv.com

OR

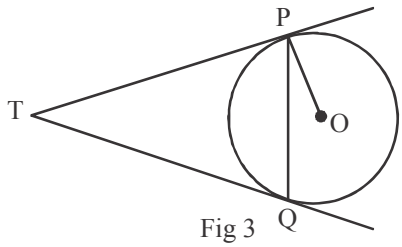

Fig 3

In Fig. 3, two tangents TP and TQ are drawn to a circle with centre O from an external point T. Prove that $\angle PTQ = 2\angle OPQ$.

Ans: Let $\angle OPQ = \theta$

$\therefore \angle TPQ = \angle TQP = 90° - \theta$ **1/2**

In ΔTPQ, $2(90° - \theta) + \angle PTQ = 180°$ **1**

$\therefore \angle PTQ = 2\theta$ **1/2**

$= 2\angle OPQ$

23.

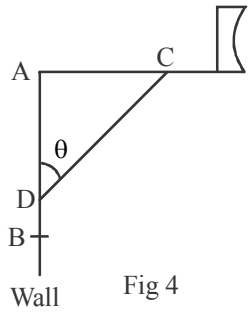

Fig 4

The rod AC of a TV disc antenna is fixed at right angle to the wall AB and a rod CD is supporting the disc as shown in Fig. 4. If AC = 1.5m long and CD = 3m, find (i) $\tan\theta$ (ii) $\sec\theta + \text{cosec}\theta$.

Ans: $\frac{AC}{CD} = \sin\theta \Rightarrow \sin\theta = \frac{1}{2} \Rightarrow \theta = 30°$ **1/2**

(i) $\tan\theta = \tan 30° = \frac{1}{\sqrt{3}}$ **1/2**

(ii) $\sec\theta + \text{cosec}\theta = \sec 30° + \text{cosec}30°$

$= \frac{2}{\sqrt{3}} + 2$ or $\frac{2(3+\sqrt{3})}{3}$ **1**

24. A piece of wire 22 cm long is bent into the form of an arc of circle subtending an angle of 60° at its centre. Find the radius of the circle.

$\left(Use\ \pi = \frac{22}{7}\right)$

Ans: $2 \times \frac{22}{7} \times r \times \frac{60°}{360°} = 22$ **1**

$\therefore r = 21$ cm **1**

25. If a number x is chosen at random from the numbers –3, –2, –1, 0, 1, 2, 3. What is the probability that $x^2 \le 4$?

Ans: Total number of outcomes = 7

Favourable outcomes are –2, –1, 0, 1, 2, i.e., 5 **1**

$\therefore \quad P(x^2 \le 4) = \frac{5}{7}$ **1**

Download from www.MsEducationTv.com

26. Find the mean of the following distribution:

Class:	3-5	5-7	7-9	9-11	11-13
Frequency:	5	10	10	7	8

Ans:

Classes	x_i	f_i	$f_x x_i$
3 – 5	4	5	20
5 – 7	6	10	60
7 – 9	8	10	80
9 – 11	10	7	70
11 – 13	12	8	96
Total		40	326

1½

$$\bar{x} = \frac{\sum f_i x_i}{\sum f_i} = \frac{326}{40} = 8.15$$

1/2

OR

Find the mode of the following data:

Class:	0-20	20-40	40-60	60-80	80-100	110-120	120-140
Frequency:	6	8	10	12	6	5	3

Ans: Modal class : 60 – 80 1/2

$$\text{Mode} = \ell + \frac{f_1 - f_0}{2f_1 - f_0 - f_2} \times h = 60 + \frac{12-10}{24-10-6} \times 20$$ 1

$= 60 + 5 = 65$ 1/2

SECTION – C

Question numbers 27 to 34 carry 3 marks each.

27. Find the quadratic polynomial whose zeroes are reciprocal of the zeroes of the polynomial $f(x) = ax^2 + bx + c$, $a \neq 0$, $c \neq 0$.

Ans: $f(x) = ax^2 + bx + c$

$$\alpha + \beta = -\frac{b}{a}, \ \alpha\beta = \frac{c}{a}$$ 1/2

$$\text{New sum of zeroes} = \frac{1}{\alpha} + \frac{1}{\beta} = -\frac{b}{c}$$ 1

$$\text{New product of zeroes} = \frac{1}{\alpha} \times \frac{1}{\beta} = \frac{a}{c}$$ 1

$\therefore$ Required quardratic polynomial $= x^2 + \frac{b}{c}x + \frac{a}{c}$ or $\left(cx^2 + bx + a\right)$ 1/2

Download from www.MsEducationTv.com

OR

Divide the polynomial $f(x) = 3x^2 - x^3 - 3x + 5$ by the polynomial $g(x) = x - 1 - x^2$ and verify the division algorithm.

Ans: 2

$$
\begin{array}{r|l}
-x^2+x-1 & -x^3+3x^2-3x+5 \quad (x-2 \\
 & -x^3+x^2-x \\
 & + \quad - \quad + \\
\hline
 & 2x^2-2x+5 \\
 & 2x^2-2x+2 \\
 & - \quad + \quad - \\
\hline
 & 3 \\
\hline
\end{array}
$$

Divisor × Quotient + Remainder

$= (-x^2+x-1)(x-2)+3$

$= -x^3+3x^2-3x+5 = \text{Dividend}$ 1

28. Determine graphically the coordinates of the vertices of a triangle, the equations of whose sides are given by $2y - x = 8$, $5y - x = 14$ and $y - 2x = 1$.

Ans:

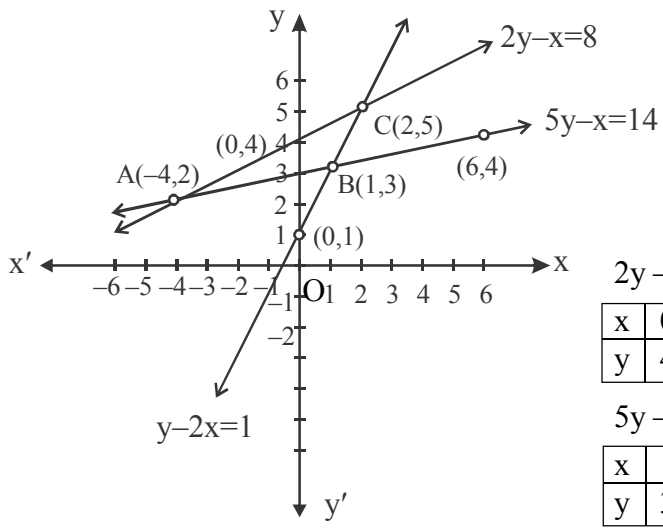

$2y - x = 8$

x	0	2	–4
y	4	5	2

$5y - x = 14$

x	1	6	–4
y	3	4	2

$y - 2x = 1$

x	1	2	0
y	3	5	1

Drawing 3 lines $1\frac{1}{2}$

Coordinates of the vertices of the triangle are A(–4, 2),

B(1, 3) and C(2, 5) $1\frac{1}{2}$

Download from www.MsEducationTv.com

OR

If 4 is the zero of the cubic polynomial $x^3 - 3x^2 - 10x + 24$, find its other two zeroes.

Ans: $x - 4$ is a factor of given polynomial.

$$
\begin{array}{r|l}
x-4 & x^3 - 3x^2 - 10x + 24 \;(\; x^2 + x - 6 \\
 & \underline{x^3 - 4x^2} \\
 & \quad -\quad + \\
 & \quad x^2 - 10x + 24 \\
 & \quad \underline{x^2 - 4x} \\
 & \quad -\quad + \\
 & \qquad -6x + 24 \\
 & \qquad \underline{-6x + 24} \\
 & \qquad + \quad - \\
 & \qquad\qquad 0
\end{array}
$$

2

$x^2 + x - 6 = (x+3)(x-2)$

$\therefore$ Other than zeroes are -3 and 2. **1**

29. In a flight of 600 km, an aircraft was slowed due to bad weather. Its average speed for the trip was reduced to 200 km/hr and time of flight increased by 30 minutes. Find the original duration of flight.

Ans: Let the speed of aircraft be x km/hr

$\therefore \dfrac{600}{x-200} - \dfrac{600}{x} = \dfrac{30}{60}$ **1**

$\Rightarrow x^2 - 200x - 240000 = 0$ **1**

$(x - 600)(x + 400) = 0$

$x = 600, -400$ (Rejected) **1/2**

Speed of aircraft = 600 km/hr

$\therefore$ Duration of flight = 1 hr **1/2**

30. Find the area of triangle PQR formed by the points P(–5, 7), Q(–4, –5) and R(4, 5).

Ans: $\text{ar(PQR)} = \dfrac{1}{2}\left[-5(-5-5) - 4(5-7) + 4(7+5)\right]$ sq. units **2**

$= \dfrac{1}{2}[50 + 8 + 48]$ sq. units

= 53 sq. units **1**

OR

If the point C(–1, 2) divides internally the line segment joining A(2, 5) and B(x, y) in the ratio 3 : 4, find the coordinates of B.

Ans: Coordinates of C are $\left(\dfrac{3x+8}{7}, \dfrac{3y+20}{7}\right) = (-1, 2)$ **$1\frac{1}{2}$**

$\Rightarrow x = -5, y = -2$ **1**

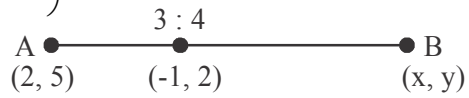

$\therefore$ Coordinates of B are (–5, –2) **1/2**

Download from www.MsEducationTv.com

31.

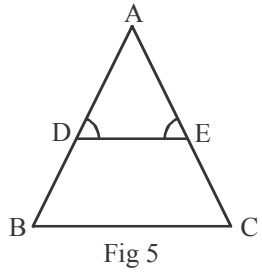

Fig 5

In Fig.5, $\angle D = \angle E$ and $\frac{AD}{DB} = \frac{AE}{EC}$, prove that BAC is an isosceles triangle.

Ans: $\angle D = \angle E \Rightarrow AE = AD$ **1**

$\therefore \frac{AD}{DB} = \frac{AE}{EC} \Rightarrow DB = EC$ **1/2**

$\Rightarrow AD + DB = AE + EC$ **1**

$\therefore AB = AC$ **1/2**

Hence ΔBAC is an isosceles triangle.

32. In a triangle, if square of one side is equal to the sum of the squares of the other two sides, then prove that the angle opposite to the first side is a right angle.

Ans: For correct given, To prove, construction and figure. **$1\frac{1}{2}$**

For correct proof. **$1\frac{1}{2}$**

33. If $\sin\theta + \cos\theta = \sqrt{3}$, then prove that $\tan\theta + \cot\theta = 1$.

Ans: $\sin\theta + \cos\theta = \sqrt{3} \Rightarrow (\sin\theta + \cos\theta)^2 = \left(\sqrt{3}\right)^2$ **1**

$\sin^2\theta + \cos^2\theta + 2\sin\theta\cos\theta = 3 \Rightarrow \sin\theta\cos\theta = 1$ **1**

$\text{L.H.S} = \tan\theta + \cot\theta = \frac{\sin\theta}{\cos\theta} + \frac{\cos\theta}{\sin\theta} = \frac{1}{\cos\theta\sin\theta} = 1 = \text{R.H.S}$ **1**

34. A cone of base radius 4 cm is divided into two parts by drawing a plane through the mid-point of its height and parallel to its base. Compare the volume of the two parts.

Ans:

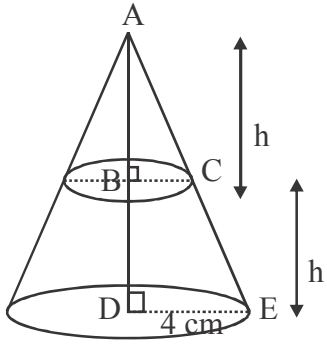

$\Delta ABC \sim \Delta ADE$, $\frac{h}{2h} = \frac{BC}{4}$ **cor. fig 1/2**

$\therefore BC = 2$ cm **1**

Ratio of volumes of two parts

$$= \frac{\frac{1}{3}\pi \times 2^2 \times h}{\frac{1}{3}\pi \times (2^2 + 4^2 + 2\times 4) \times h}$$ **1**

$= \frac{4}{28} = \frac{1}{7}$ or 1 : 7 (accept 7 : 1 also) **1/2**

Download from www.MsEducationTv.com

SECTION – D

Question numbers 35 to 40 carry 4 marks each.

35. Show that the square of any positive integer cannot be of form (5q + 2) or (5q +3) for any integer q.

Ans: Let a be any positive integer. Take b = 5 as the divisor.

$\therefore$ a = 5m + r , r = 0,1,2,3,4 — **1**

Case-1 : $a = 5m \Rightarrow a^2 = 25m^2 = 5(5m^2) = 5q$

Case-2 : $a = 5m+1 \Rightarrow a^2 = 5(5m^2 + 2m) + 1 = 5q + 1$

Case-3 : $a = 5m+2 \Rightarrow a^2 = 5(5m^2 + 4m) + 4 = 5q + 4$

Case-4 : $a = 5m+3 \Rightarrow a^2 = 5(5m^2 + 6m + 1) + 4 = 5q + 4$

Case-5 : $a = 5m+4 \Rightarrow a^2 = 5(5m^2 + 8m + 3) + 1 = 5q + 1$

1/2 for each case = $2\frac{1}{2}$

Hence square of any positive integer cannot be of the form (5q + 2) or (5q + 3) for any integer q. — **1/2**

OR

Prove that one of every three consecutive positive integers is divisible by 3.

Ans: Let n be any positive integer. Divide it by 3.

$\therefore$ n = 3q + r, r = 0, 1, 2 — **1**

Case-1 : n = 3q (divisible by 3)

n + 1 = 3q + 1, n + 2 = 3q + 2

Case-2 : n = 3q + 1 $\Rightarrow$ n + 1 = 3q + 2, n + 2 = 3q + 3 (divisible by 3)

Case-3 : n = 3q + 2 $\Rightarrow$ n + 1 = 3q + 3 (divisible by 3), n + 2 = 3q + 4

1 for each case = 3

36. The sum of four consecutive numbers in AP is 32 and the ratio of product of the first and last terms to the product of two middle terms is 7:15. Find the numbers.

Ans: Let four consecutive number be a – 3d, a – d, a + d, a + 3d — **1/2**

Sum = 32 $\therefore$ 4a = 32 $\Rightarrow$ a = 8 — **1/2**

$$\frac{(a-3d)(a+3d)}{(a-d)(a+d)} = \frac{7}{15} \Rightarrow 15(64-9d^2) = 7(64-d^2)$$ — **1**

$\therefore$ $d^2 = 4 \Rightarrow d = \pm 2$ — **1**

Four numbers are 2, 6, 10, 14. — **1**

OR

Solve: 1+ 4 + 7 + 10 +…+ x = 287

Ans: $x = a_n = 1 + 3n - 3 = 3n - 2$ — **1**

$$S_n = 287 \Rightarrow \frac{n}{2}[1 + 3n - 2] = 287$$ — **1**

$\therefore$ $3n^2 - n - 574 = 0$ — **1/2**

$(n-14)(3n+41) = 0 \Rightarrow n = 14$ — **1**

$\therefore$ x = 3n – 2 = 40 — **1/2**

Download from www.MsEducationTv.com

37. Draw a line segment AB of length 7 cm. Taking A as centre, draw a circle of radius 3 cm and taking B as centre, draw another circle of radius 2 cm. Construct tangents to each circle from the centre of the other circle.

Ans: Constructing the circles of radii 3 cm and 2 cm. **1**

Constructing the tangents. **3**

38. A vertical tower stands on a horizontal plane and is surmounted by a vertical flag-staff of height 6 m. At a point on the plane, the angle of elevation of the bottom and top of the flag-staff are 30° and 45° respectively. Find the height of the tower. (Take $\sqrt{3} = 1.73$)

Ans: **cor. fig 1**

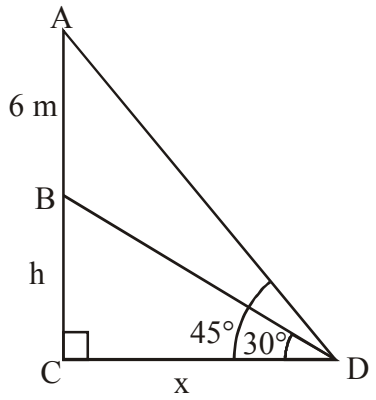

$$\frac{h}{x} = \tan 30° \qquad \textbf{1}$$

$$\Rightarrow x = h\sqrt{3}$$

$$\frac{6+h}{x} = \tan 45° \Rightarrow 6 + h = x \qquad \textbf{1}$$

$$\therefore h = \frac{6}{\sqrt{3}-1} = 3(\sqrt{3}+1) = 3 \times 2.73 \text{ m}$$

$$= 8.19 \text{ m} \qquad \textbf{1}$$

39. A bucket in the form of a frustum of a cone of height 30 cm with radii of its lower and upper ends as 10 cm and 20 cm respectively. Find the capacity of the bucket. Also find the total cost of milk that can completely fill the bucket at the rate of 40 per litre. $\left(\text{Use } \pi = \frac{22}{7}\right)$

Ans: Capacity of bucket $= \frac{1}{3}\pi h\left(r_1^2 + r_2^2 + r_1 r_2\right)$

$$= \frac{1}{3} \times \frac{22}{7} \times 30\left(10^2 + 20^2 + 10 \times 20\right) \text{cm}^3 \qquad \textbf{1}$$

$$= 22000 \text{ cm}^3 \qquad \textbf{1}\frac{\textbf{1}}{\textbf{2}}$$

$$= 22l \qquad \textbf{1/2}$$

Cost of milk = 40 × 22 = 880 **1**

40. The following table gives production yield per hectare (in quintals) of wheat of 100 farms of a village:

Production yield/hect.	40-45	45-50	50-55	55-60	60-65	65-70
No. of farms	4	6	16	20	30	24

Change the distribution to 'a more than' type distribution and draw its ogive.

Download from www.MsEducationTv.com

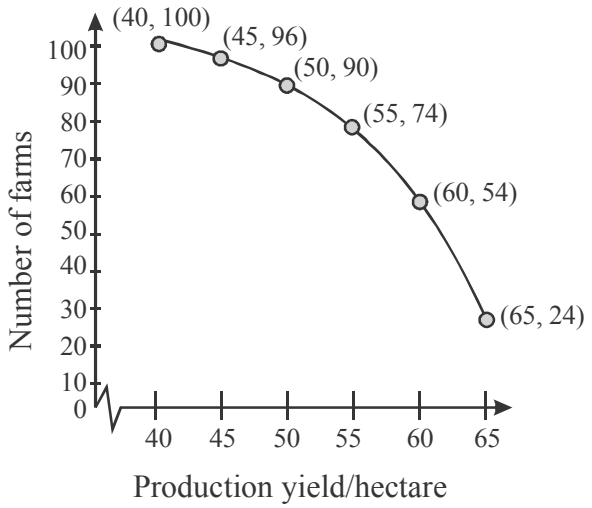

Ans:

Production yield/hectare	No. of forms
More than or equal to 40	100
More than or equal to 45	96
More than or equal to 50	90
More than or equal to 55	74
More than or equal to 60	54
More than or equal to 65	24
Total	

2

2

Download from www.MsEducationTv.com

OR

The median of the following data is 525. Find the values of x and y, if total frequency is 100:

Class :	0-100	100-200	200-300	300-400	400-500	500-600	600-700	700-800	800-900	900-1000
Frequency:	2	5	x	12	17	20	y	9	7	4

Ans:

Classes	Frequency	Cumulative frequency
0-100	2	2
100-200	5	7
200-300	x	7 + x
300-400	12	19 + x
400-500	17	36 + x
500-600	20	56 + x
600-700	y	56 + x + y
700-800	9	65 + x+ y
800-900	7	72 + x+ y
900-1000	4	76 + x+ y
Total	100	

→ Median class **2**

$76 + x + y = 100 \Rightarrow x + y = 24$ ... (i) **1/2**

500 – 600 is the median class

$$\text{Median} = \ell + \frac{\frac{n}{2} - cf}{f} \times h$$

$$\Rightarrow 525 = 500 + \frac{50 - 36 - x}{20} \times 100$$

Solving we get, x = 9 **1**

From (i), y = 15 **1/2**

Download from www.MsEducationTv.com